Circuit Rules – Practice Name ……

1.

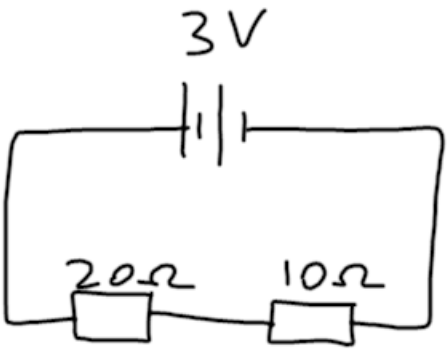

a) Is this a series or parallel circuit?

b) What is the current in the circuit?

c) What is the voltage across the 10Ω resistor?

d) What is the voltage across the 20Ω resistor?

2.

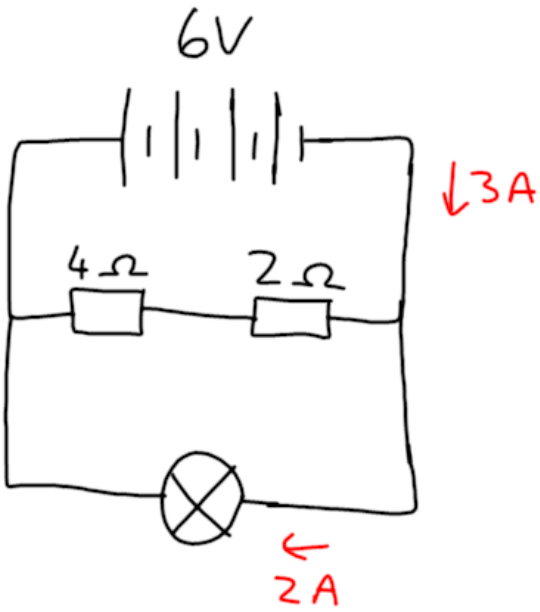

a) What is the voltage across the bulb?

b) What is the resistance of the bulb?

c) What is the current through the 2Ω resistor?

d) What is the voltage across the 2Ω resistor?

e) What is the voltage across the 4Ω resistor?

3.

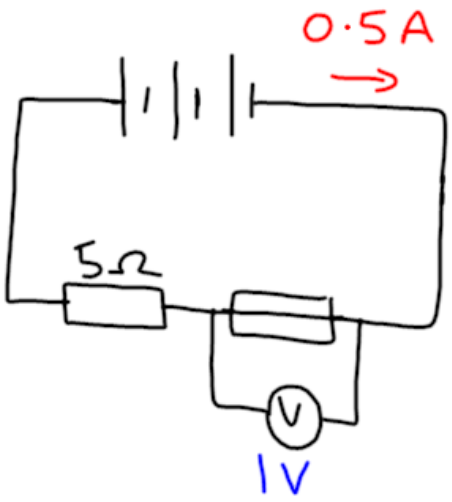

a) What is the current through the fuse?

b) What is the current through the resistor?

c) What is the voltage across the 5Ω resistor?

d) What is the resistance of the fuse?

e) What is the voltage across the cells?

4.

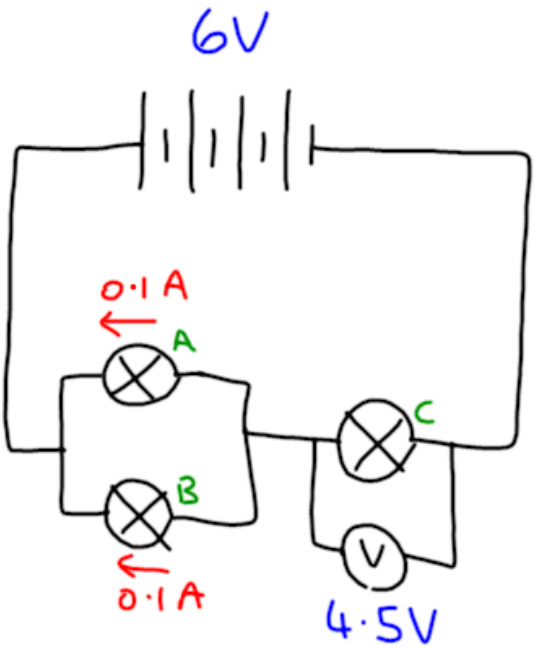

a) What is the current through bulb C?

b) What is the resistance of bulb C?

c) What is the voltage across bulb A?

d) What is the voltage across bulb B?

e) What is the resistance of bulb A?